Minibeast Addition

Write the answers in the circles. Then write the number sentence on the line below.

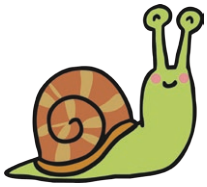 + 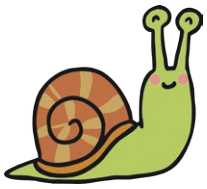 = ◯

_____

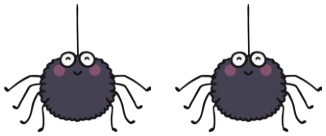 + 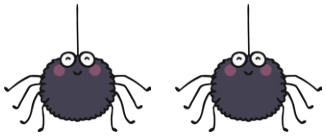 = ◯

_____

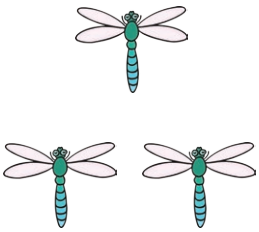 + 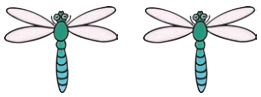 = ◯

_____

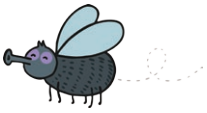 + = ◯

_____

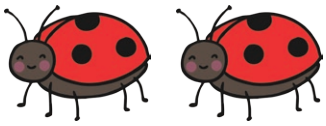 + 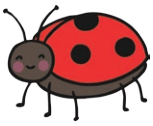 = ◯

_____

Minibeast Addition

Write the answers in the circles. Then write the number sentence on the line below.

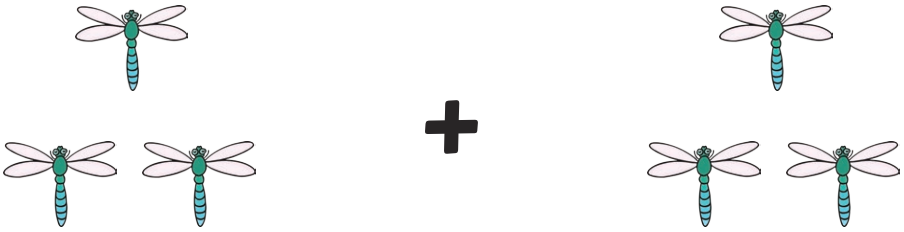

_____

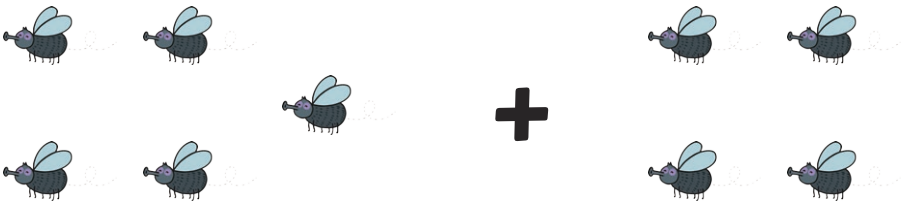

_____

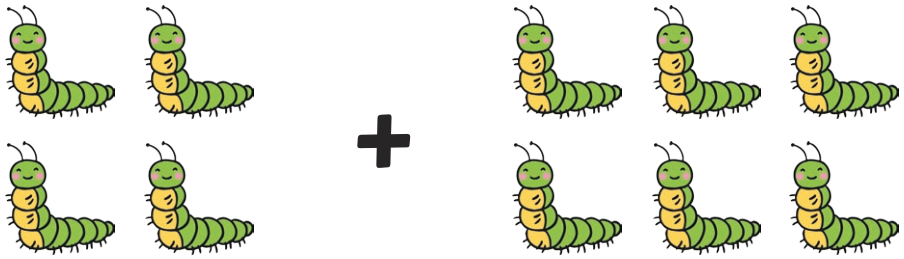

_____

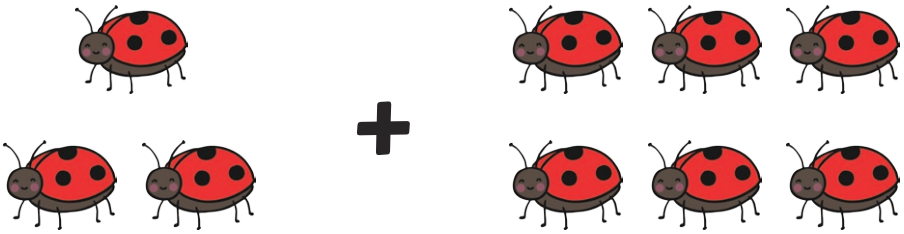

_____

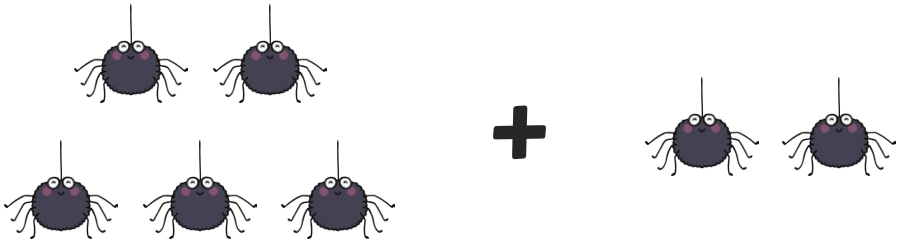

_____

Minibeast Addition

Write the answers in the circles. Then write the number sentence on the line below.

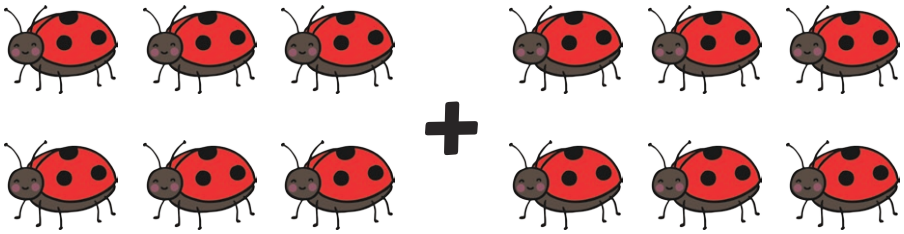

_____

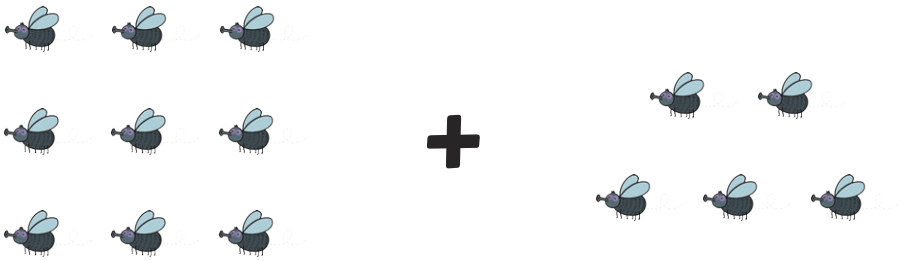

_____

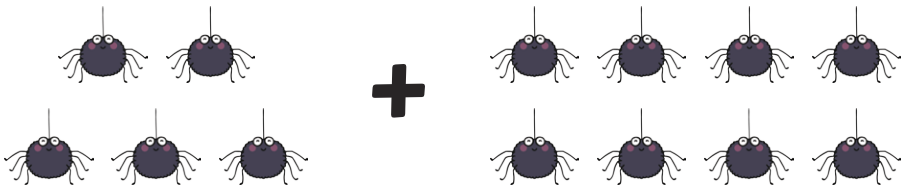

_____

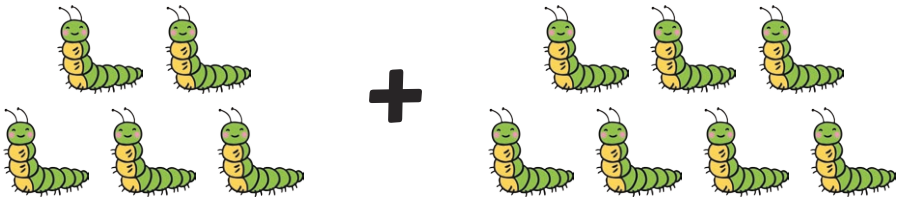

_____

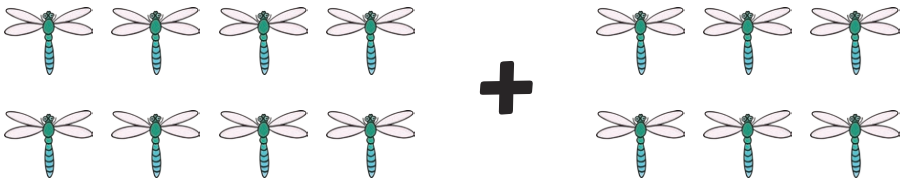

_____